Government of **Western Australia**
School Curriculum and Standards Authority

ATAR course examination, 2021

Question/Answer booklet

PHYSICAL EDUCATION STUDIES

Place one of your candidate identification labels in this box.

Ensure the label is straight and within the lines of this box.

WA student number: In figures

In words _____

_____

Number of additional answer booklets used (if applicable):

Time allowed for this paper

Reading time before commencing work: ten minutes
Working time: two and a half hours

Materials required/recommended for this paper

To be provided by the supervisor

This Question/Answer booklet
Multiple-choice answer sheet

To be provided by the candidate

Standard items: pens (blue/black preferred), pencils (including coloured), sharpener, correction fluid/tape, eraser, ruler, highlighters

Special Items: up to three calculators, which do not have the capacity to create or store programmes or text, are permitted in this ATAR course examination

Important note to candidates

No other items may be taken into the examination room. It is **your** responsibility to ensure that you do not have any unauthorised material. If you have any unauthorised material with you, hand it to the supervisor **before** reading any further.

Copyright © School Curriculum and Standards Authority 2021

Ref: 21-067

2022/2189
Web version of 2021/59592

PES

Structure of the examination

The Physical Education Studies ATAR course examination consists of a written component and a practical (performance) component.

Structure of this paper

Section	Number of questions available	Number of questions to be answered	Suggested working time (minutes)	Marks available	Percentage of written examination
Section One Multiple-choice	20	20	30	20	20
Section Two Short answer	7	7	70	62	50
Section Three Extended answer	4	2	50	30	30
				Total	100

Instructions to candidates

1. The rules for the conduct of the Western Australian external examinations are detailed in the *Year 12 Information Handbook 2021: Part II Examinations*. Sitting this examination implies that you agree to abide by these rules.

2. Write your answers in this Question/Answer booklet preferably using a blue/black pen. Do not use erasable or gel pens.

3. Answer the questions according to the following instructions.

   Section One: Answer all questions on the separate Multiple-choice answer sheet provided. For each question, shade the box to indicate your answer. Use only a blue or black pen to shade the boxes. Do not use erasable or gel pens. If you make a mistake, place a cross through that square, then shade your new answer. Do not erase or use correction fluid/tape. Marks will not be deducted for incorrect answers. No marks will be given if more than one answer is completed for any question.

   Section Two: Write your answers in this Question/Answer booklet. Wherever possible, confine your answers to the line spaces provided.

   Section Three: Consists of four questions. You must answer two questions. Write your answers in this Question/Answer booklet.

4. You must be careful to confine your answers to the specific questions asked and to follow any instructions that are specific to a particular question.

5. Supplementary pages for planning/continuing your answers to questions are provided at the end of this Question/Answer booklet. If you use these pages to continue an answer, indicate at the original answer where the answer is continued, i.e. give the page number.

DO NOT WRITE IN THIS AREA AS IT WILL BE CUT OFF

Section One: Multiple-choice **20% (20 Marks)**

This section has **20** questions. Answer **all** questions on the separate Multiple-choice answer sheet provided. For each question, shade the box to indicate your answer. Use only a blue or black pen to shade the boxes. Do not use erasable or gel pens. If you make a mistake, place a cross through that square, then shade your new answer. Do not erase or use correction fluid/tape. Marks will not be deducted for incorrect answers. No marks will be given if more than one answer is completed for any question.

Suggested working time: 30 minutes.

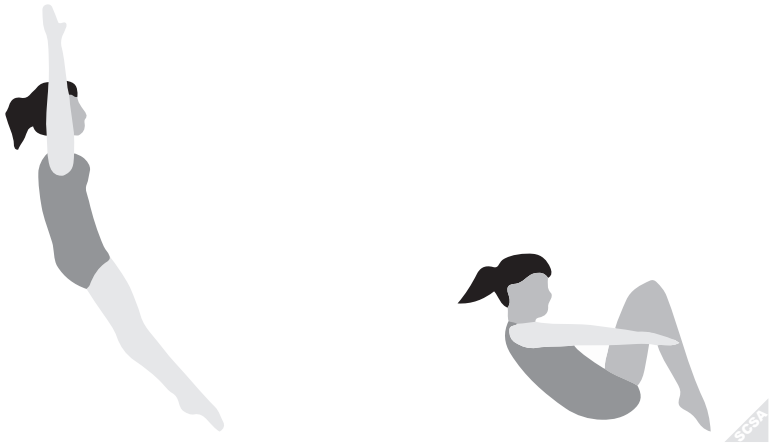

Layout **Tuck**

1. During a vault routine, a gymnast moves from a layout to a tuck position and back into a layout to land. In this routine, the angular momentum will

   (a) alternate from large to small to large.
   (b) alternate from small to large to small.
   (c) be non-existent.
   (d) remain the same.

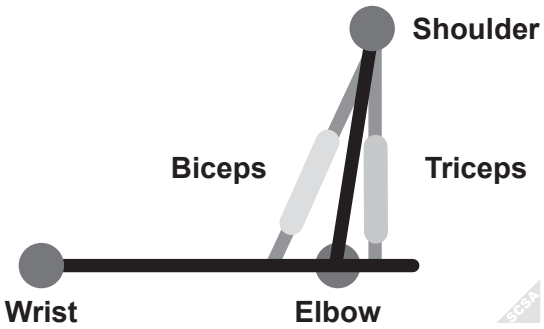

2. Above is a schematic diagram of the human elbow. Which statement is correct?

   (a) A bicep curl uses a first-class lever.
   (b) A tricep extension uses a first-class lever.
   (c) A bicep curl uses a second-class lever.
   (d) A tricep extension uses a second-class lever.

DO NOT WRITE IN THIS AREA AS IT WILL BE CUT OFF

3. According to the sliding filament theory, when a muscle fibre shortens, which of the following also shortens?

(a) actin
(b) myosin
(c) sarcomere
(d) Z-line

4. During a muscle contraction, the cross-bridge cycle, whereby myofilaments are continuously detached and reattached, occurs. What is the major chemical involved in making the detachment occur?

(a) ATP
(b) ADP
(c) calcium
(d) tropomyosin

5.

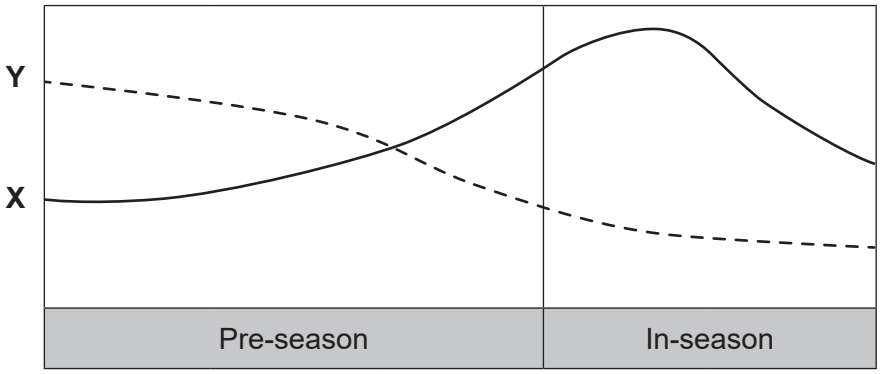

For the training program below, what does the line labelled 'X' represent?

(a) intensity
(b) duration
(c) frequency
(d) volume

6. Identify the correct reason why a golf ball is made with dimples.

(a) The boundary layer separates later, causing a decrease in form drag.
(b) The boundary layer separates later, causing an increase in form drag.
(c) The boundary layer separates earlier, causing a decrease in form drag.
(d) The boundary layer separates earlier, causing an increase in form drag.

7. To **reduce** social loafing in a team environment, a coach would

(a) make tasks and drills more challenging and difficult.
(b) identify key performance indicators for each team member.
(c) mix groups so players are with unfamiliar team-mates.
(d) mix groups so players are with a large number of team-mates.

DO NOT WRITE IN THIS AREA AS IT WILL BE CUT OFF

8. To teach hurdles to a beginner track athlete, a coach breaks up the skill and uses the following individual drills:

1. lead leg → 2. trail leg → 3. stepping between hurdles → 4. run the event.

What is this coaching activity called?

(a) chaining
(b) simple to complex
(c) whole-part-whole
(d) shaping

9. A rugby player has just completed a high intensity running session. Which of the following snacks would be **least** beneficial to the player if eaten immediately after the session?

(a) jam sandwich with a glass of water
(b) some lollies with a sports drink
(c) chicken and salad with a glass of water
(d) muesli bar with a sports drink

10. You are a coach of an under-13 hockey team and they have not been performing well during games. Which of the following categories of transfer of learning would you try to incorporate that would be of **most** benefit for the team?

(a) skill to competition
(b) practice to theory
(c) training to competition
(d) skill to skill

11. In the lead-up to an event, an élite endurance athlete would increase their carbohydrate intake. This process, also known as ‘carbohydrate loading’,

(a) requires no change to training load leading up to the event.
(b) increases muscle glycogen stores prior to the race.
(c) is intended to prolong the use of fats as the major fuel source.
(d) requires an increase to training load leading up to the event.

DO NOT WRITE IN THIS AREA AS IT WILL BE CUT OFF

12.

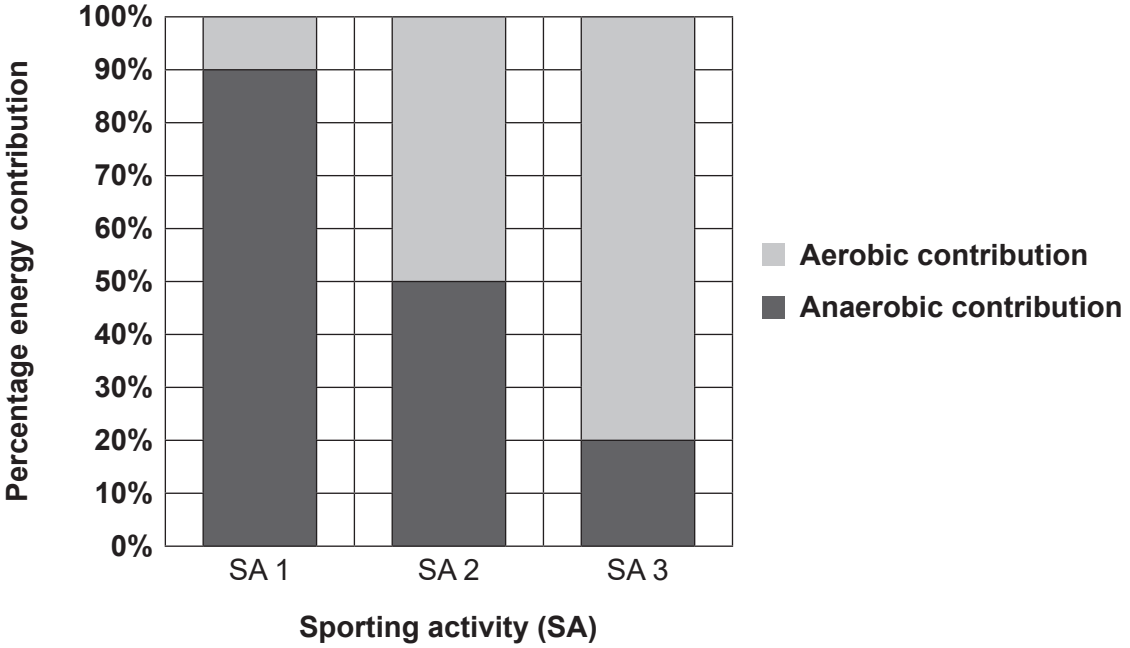

The graph below shows energy contributions for various sporting activities.

Match the sporting activity (SA) with the correct track event.

	SA1	SA2	SA3
(a)	100 m	400 m	5000 m
(b)	5000 m	100 m	400 m
(c)	1000 m	400 m	5000 m
(d)	100 m	5000 m	400 m

13. There is evidence from research that suggests the stimulant caffeine can enhance performance in high-intensity exercise of a short duration (of up to five minutes). This performance enhancement is **most** likely due to

(a) increased glycogen-storing capacity.
(b) increased reaction time.
(c) decreased release of adrenaline.
(d) decreased perception of fatigue or effort.

DO NOT WRITE IN THIS AREA AS IT WILL BE CUT OFF

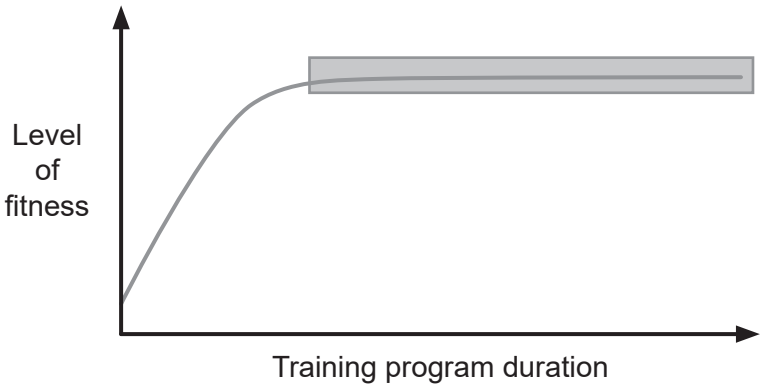

14. What does the shaded area on the graph above **best** represent?

(a) peaking
(b) recovery
(c) maintenance
(d) overtraining

15.

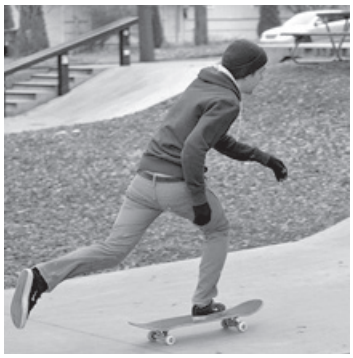

Which biomechanical concept is the skater below applying when he pushes against the ground to keep the board moving?

(a) inertia
(b) balance
(c) spin
(d) torque

16.

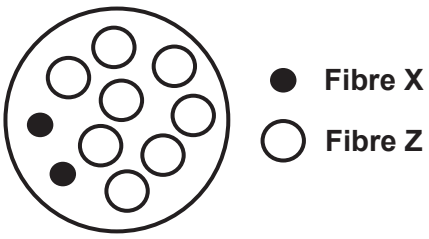

The diagram below is a cross-sectional sample of skeletal muscle viewed under a microscope.

Which statement is correct?

(a) Fibre X is Type II and the sample belongs to a triathlete.
(b) Fibre Z is Type II and the sample belongs to a long jumper.
(c) Fibre X is Type I and the sample belongs to a 50 m swimmer.
(d) Fibre Z is Type I and the sample belongs to a 5000 m runner.

DO NOT WRITE IN THIS AREA AS IT WILL BE CUT OFF

17. Which statement is the **most** correct in reference to the coefficient of restitution of a ball that is bouncing?

(a) velocity before and after the bounce is the same
(b) velocity before is greater than after the bounce
(c) velocity before is less than after the bounce
(d) velocity is irrelevant

18.

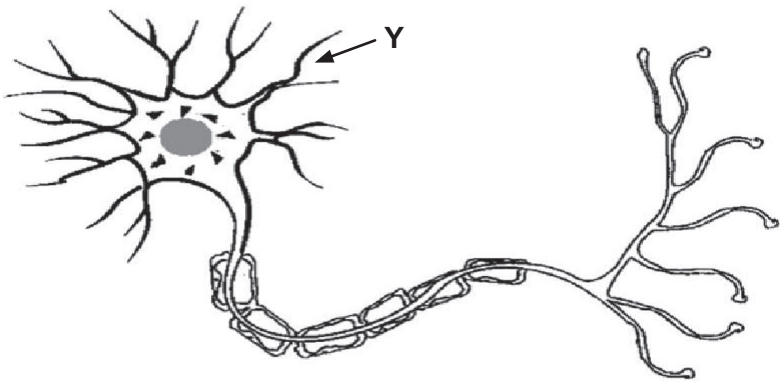

What is the name of the part of the diagram labelled 'Y'?

(a) axon
(b) dendrite
(c) motor unit
(d) nucleus

19. Which is the **best** method a coach could use to evaluate a gymnast's performance to detect errors?

(a) reflective journal
(b) questionnaire
(c) video analysis
(d) heart rate monitor

20. Piloerection (goose bumps) occurs when an athlete performs under what conditions?

(a) humid
(b) hot
(c) altitude
(d) cold

End of Section One

DO NOT WRITE IN THIS AREA AS IT WILL BE CUT OFF

Section Two: Short answer **50% (62 Marks)**

This section has **seven** questions. Answer **all** questions. Write your answers in the spaces provided.

Use a blue or black pen (**not** pencil) for this section.

Supplementary pages for planning/continuing your answers to questions are provided at the end of this Question/Answer booklet. If you use these pages to continue an answer, indicate at the original answer where the answer is continued, i.e. give the page number.

Suggested working time: 70 minutes.

Question 21 **(6 marks)**

For copyright reasons this photograph cannot be reproduced in the online version of this document, but may be viewed at the link listed on the acknowledgements page.

Damon Heta is a professional darts player from Western Australia. On 19 January 2020, he won a two-year Professional Darts Corporation tour card to play on the Pro Tour.

In the space provided, draw a graph of the force-length for muscle contraction and explain its application to the starting position as indicated in the above dart-throwing progression.

DO NOT WRITE IN THIS AREA AS IT WILL BE CUT OFF

Question 22 **(10 marks)**

For copyright reasons this photograph cannot be reproduced in the online version of this document, but may be viewed at the link listed on the acknowledgements page.

Australia's national rugby union team, the Wallabies, ended 2020 by drawing with Argentina for their third drawn game from six Tests for that year. All three draws had Reece Hodge miss a late penalty kick that would have sealed a win for Australia. Relaxation is a mental skill strategy Reece could have used to assist him to be more successful with his penalty kicks.

(a) (i) Define 'relaxation'. (2 marks)

(ii) Name and outline **one** relaxation technique and how it would assist Reece to be more successful with his penalty kicks. (3 marks)

DO NOT WRITE IN THIS AREA AS IT WILL BE CUT OFF

When kicking for goal, Reece needs to apply the biomechanical principle of force-motion.

(b) (i) Define Newton's Second Law of Motion. (2 marks)

(ii) Outline **three** ways in which Newton's Second Law of Motion would assist Reece to kick the ball for distance. (3 marks)

One:

Two:

Three:

DO NOT WRITE IN THIS AREA AS IT WILL BE CUT OFF

Question 23 **(9 marks)**

Due to unforeseen circumstances in 2020–2021, many Australian professional sports organisations had to restructure their competitions. Clubs were grouped together and relocated to different parts of Australia to live in 'hubs' within which they had to train, eat, sleep and play. Hub life saw players away from their families and friends for extended periods and play matches without crowds. It also saw a number of players break the strict hub rules.

(a) Define the term 'group cohesion'. (1 mark)

(b) Describe **four** strategies coaches could have used to ensure that positive group cohesion occurred within their teams during their time in the hub. (8 marks)

One:

Two:

Three:

Four:

DO NOT WRITE IN THIS AREA AS IT WILL BE CUT OFF

Question 24 **(10 marks)**

For copyright reasons this photograph cannot be reproduced in the online version of this document, but may be viewed at the link listed on the acknowledgements page.

The most recent America's Cup (March 2021) was raced in New Zealand with the AC75 class of boat, a hydrofoil monohull. When the boat's velocity increases, it is elevated out of the water.

(a) Name the biomechanical concept a winged keel is designed around. (1 mark)

(b)

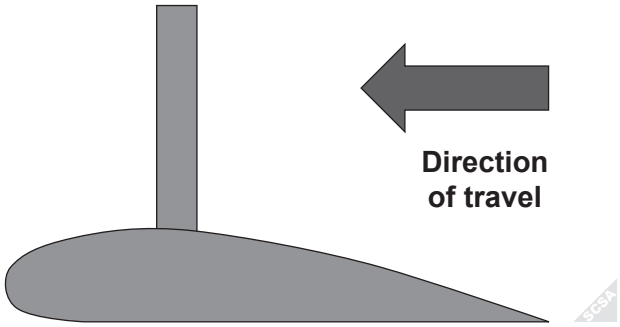

Label the diagram below and explain how the principle from part (a) works to increase the velocity of the boat. (9 marks)

DO NOT WRITE IN THIS AREA AS IT WILL BE CUT OFF

Question 25 **(10 marks)**

Australian runner, Sinead Diver, ran the third fastest marathon for an Australian female at the London Marathon in 2019.

(a) (i) Define the term 'peaking'. (2 marks)

(ii) Describe how Sinead could ensure 'peaking' occurs in her training. (2 marks)

(b) List **three** ways in which Sinead could adjust her fitness training for the two weeks before a marathon. (3 marks)

One:

Two:

Three:

A golfer is preparing for a golf tournament.

(c) Would the golfer adjust their training program in the same way Sinead has to prepare for a marathon? Justify your response. (3 marks)

DO NOT WRITE IN THIS AREA AS IT WILL BE CUT OFF

Question 26 **(9 marks)**

In January 2021, Western Australian, Liam Hendriks, became the highest paid relief pitcher in American Major League Baseball when he signed up with the Chicago White Sox. He can throw many types of pitches to attempt to deceive the batter by changing the type of spin on the ball.

(a)

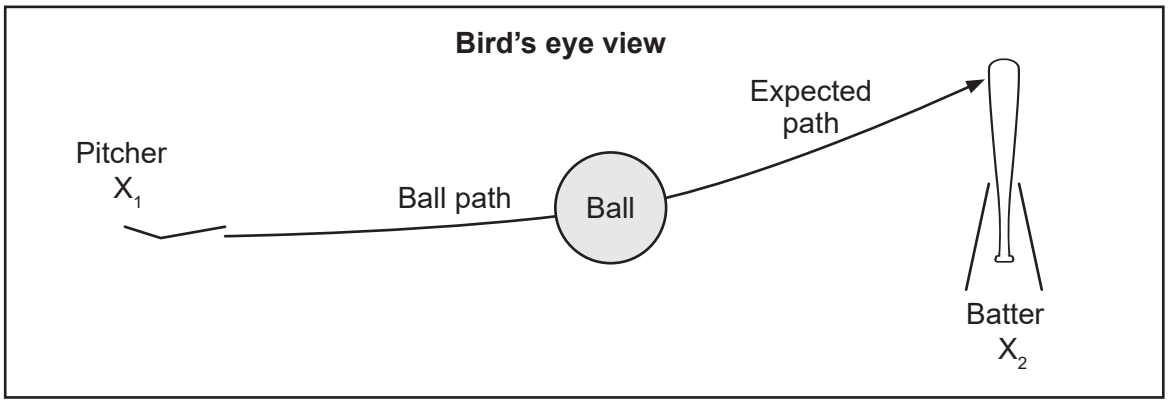

On the ball below, draw the direction of the spin for a right-handed curveball pitch moving away from the right-handed hitter. (1 mark)

(b) Explain the biomechanics behind how the curveball moves away from a right-handed hitter. (8 marks)

DO NOT WRITE IN THIS AREA AS IT WILL BE CUT OFF

Question 27 **(8 marks)**

In the condensed 2020 AFL season, teams had shorter breaks between matches. Carlton's co-captain, Patrick Cripps, sustained a corked thigh playing against Collingwood and had four days recovery time before he was due to play against Greater Western Sydney.

For copyright reasons this photograph cannot be reproduced in the online version of this document.

(a) A recovery strategy Carlton employed for the team in their four-day break was having sessions of pool running, similar to the image shown above. Outline **two** ways in which this therapy would assist the player's recovery. (2 marks)

One: _____

_____

_____

Two: _____

_____

_____

(b) (i) Name and outline **two** other recovery methods Patrick could have used as part of his recovery. (4 marks)

One: _____

_____

_____

_____

Two: _____

_____

_____

_____

_____

DO NOT WRITE IN THIS AREA AS IT WILL BE CUT OFF

(ii) For each recovery method in part (b)(i), outline a benefit to Patrick of using this method. (2 marks)

One: _____

_____

_____

Two: _____

_____

_____

End of Section Two

DO NOT WRITE IN THIS AREA AS IT WILL BE CUT OFF

Section Three: Extended answer **30% (30 Marks)**

This section contains **four** questions. You must answer **two** questions. Write your answers in the spaces provided.

Supplementary pages for planning/continuing your answers to questions are provided at the end of this Question/Answer booklet. If you use these pages to continue an answer, indicate at the original answer where the answer is continued, i.e. give the page number.

Suggested working time: 50 minutes.

Question 28 **(15 marks)**

Discuss **four** reasons why a coach would use each of the leadership styles listed below. For each style, outline **one** negative impact it might have on athletes or situations.

Leadership styles:
- authoritarian
- laissez-faire
- democratic.

DO NOT WRITE IN THIS AREA AS IT WILL BE CUT OFF

DO NOT WRITE IN THIS AREA AS IT WILL BE CUT OFF

Question 29 **(15 marks)**

For copyright reasons this photograph cannot be reproduced in the online version of this document, but may be viewed at the link listed on the acknowledgements page.

On 16 April 2019, Belgian cyclist, Victor Campenaerts, set a World Record of 55.089 km for the longest distance cycled in an hour. In preparation for his record attempt, Campenaerts slept in an altitude tent that simulated a height of 3000 m.

(a) Describe why Campenaerts slept in the tent. Identify and outline **four** physiological adaptations that would improve his chances of breaking the world record. (10 marks)

DO NOT WRITE IN THIS AREA AS IT WILL BE CUT OFF

In an interview, Campenaerts stated that he chose to wear a short-sleeved skinsuit and a helmet without a visor to increase his cooling ability during the ride.

(b) Outline the **three** cooling mechanisms Campenaerts' body used during his ride and identify **two** physiological responses that occurred to help his body dissipate (lose) heat. (5 marks)

DO NOT WRITE IN THIS AREA AS IT WILL BE CUT OFF

Question 30 **(15 marks)**

(a) Draw and label a diagram showing the **five** key structures of skeletal muscle and outline each structure. (10 marks)

Diagram of skeletal muscle

DO NOT WRITE IN THIS AREA AS IT WILL BE CUT OFF

(b) Outline **three** differences between Type IIa and Type IIb muscle fibres and identify an athletic event that best suits each type. (5 marks)

DO NOT WRITE IN THIS AREA AS IT WILL BE CUT OFF

Question 31 **(15 marks)**

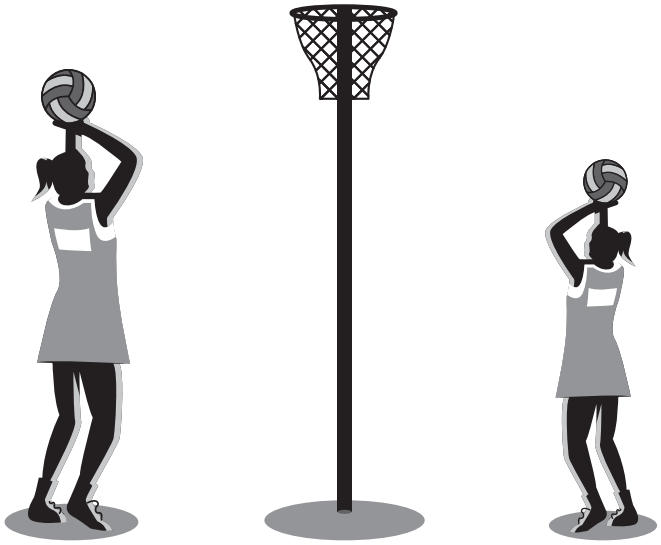

The image above is of two netball players ready to shoot for goal. Athlete A is taller than Athlete B. Both players are the same distance away from the goal.

(a) Define 'optimal projection' and explain how it would affect both the players' shots for goal. (5 marks)

DO NOT WRITE IN THIS AREA AS IT WILL BE CUT OFF

An élite netball player depends on their rapid detection of the ball and the fast reflexes of their central nervous system to produce the body's movements to intercept the ball.

(b) Name and outline the function of the **five** key components of the neuromuscular system that makes the movement to intercept happen. (10 marks)

End of questions

DO NOT WRITE IN THIS AREA AS IT WILL BE CUT OFF

Supplementary page

Question number: _____

DO NOT WRITE IN THIS AREA AS IT WILL BE CUT OFF

Supplementary page

Question number: _____

DO NOT WRITE IN THIS AREA AS IT WILL BE CUT OFF

Supplementary page

Question number: _____

DO NOT WRITE IN THIS AREA AS IT WILL BE CUT OFF

Supplementary page

Question number: _____

DO NOT WRITE IN THIS AREA AS IT WILL BE CUT OFF

Supplementary page

Question number: _____

DO NOT WRITE IN THIS AREA AS IT WILL BE CUT OFF

Supplementary page

Question number: _____

DO NOT WRITE IN THIS AREA AS IT WILL BE CUT OFF

ACKNOWLEDGEMENTS

Question 15 Ylev. (n.d.). *Skateboard* [Photograph]. Retrieved April, 2021, from https://search.creativecommons.org/photos/6731a2c1-b119-483a-b403-38bd5c0c1226
Used under a Creative Commons Attribution 2.0 Generic licence.

Question 18 Hayes, N. (2017). … [Diagram]. Retrieved April, 2021, from https://pixabay.com/vectors/ …

Question 21 Adapted from: Jimsy. (n.d.). *Person who darts* [Diagram]. Retrieved May, 2021, from https://www.pixtastock.com/illustration/35040500

Question 22 Adapted from: Cornaga, A. (2020). [Photograph of Reece Hodge's penalty kick in Bledisloe Cup match Wellington]. Retrieved May, 2021, from https://www.abc.net.au/news/2020-11-05/bledisloe-cup-wallabies-to-start-reece-hodge-against-all-blacks/12852122

Question 24 Adapted from: Craig, M. (2020). [Photograph of Italy's Luna Rossa yacht competing in the America's Cup World Series]. Retrieved April, 2021, from https://apnews.com/article/mlb-sailing-auckland-sports-asia-new-zealand-edb3704cefe5d9dc43cd19e39eb0268a

Question 27 Adapted from: [Photograph of man aqua jogging]. (n.d.). Retrieved April, 2021, from https://www.flrunning.com/blog/cross-training-in-the-water-with-aqua-jogging-14143

Question 29 [Photograph of Victor Campenaerts breaking UHI hour record]. (2019). Retrieved May, 2021, from https://www.slowtwitch.com/articles/images/1/179701-largest_Campenaerts_hour1.png

This document – apart from any third party copyright material contained in it – may be freely copied, or communicated on an intranet, for non-commercial purposes in educational institutions, provided that it is not changed and that the School Curriculum and Standards Authority is acknowledged as the copyright owner, and that the Authority's moral rights are not infringed.

Copying or communication for any other purpose can be done only within the terms of the *Copyright Act 1968* or with prior written permission of the School Curriculum and Standards Authority. Copying or communication of any third party copyright material can be done only within the terms of the *Copyright Act 1968* or with permission of the copyright owners.

Any content in this document that has been derived from the Australian Curriculum may be used under the terms of the Creative Commons Attribution 4.0 International (CC BY) licence.

An *Acknowledgements variation* document is available on the Authority website.

Published by the School Curriculum and Standards Authority of Western Australia
303 Sevenoaks Street
CANNINGTON WA 6107